1	National Heroes Day in St. Vincent and the Grenadines is celebrated on E. January 22nd F. March 14th G. May 1st H. August 1st
2	Participation in Physical Education can do all of the following **EXCEPT** A. improve physical fitness B. help develop skills in many disciplines C. promote fair play and good sportsmanship D. increase the risk of heart disease
3	Which of the following is named after the first Prime Minister of St. Vincent and Grenadines? A. The E. T. Joshua Airport B. The J. F. Mitchell Airport C. The Milton Cato Memorial Hospital D. The Sir Louis Straker Resource Centre
4	An Eco-tourist to St. Vincent and the Grenadines is likely to visit all of the following **EXCEPT** A. Fort Charlotte B. Botanical Gardens C. Vermont Nature Trails D. Bequia Turtle Sanctuary
5	Which one of these foods was brought to St. Vincent and the Grenadines from the South Sea Islands? A. Dasheen B. Plantain C. Banana D. Breadfruit

6 Which country is correctly matched to one of its exports?

	COUNTRY	EXPORT
A.	Barbados	Oil
B.	St. Vincent	Cement
C.	Guyana	Timber
D.	Grenada	Sugar

7 John lives in Sandy Bay. He spends his Easter vacation in Union Island. What type of tourist is John?

A. Cruise
B. Domestic
C. Regional
D. International

8 Gia disembarks a LIAT flight at Point Salines International Airport. In which country is she?

A. Barbados
B. Grenada
C. St. Lucia
D. Martinique

9 Mabuiga is a Garifuna word meaning good morning. In which one of these countries is it most likely to be spoken?

A. Cuba
B. St. Kitts
C. Barbados
D. Dominica

10 People of East Indian descent **FIRST** came to the Caribbean to work mainly as

A. slaves
B. shop keepers
C. business owners
D. indentured servants

11

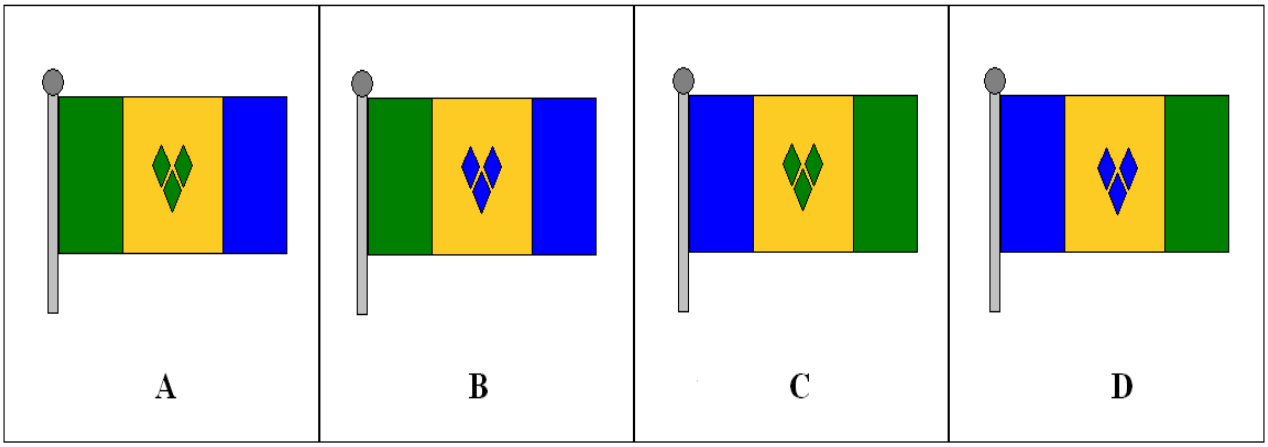

Which flag represents that of St. Vincent and the Grenadines?

12 Which one of these celebrations has a religious origin?

A. Labour Day
B. Christmas Day
C. Fisherman's Day
D. National Heroes Day

13 Shato is a Carib Chief or Ouboutou. He most likely gained his position by

E. being elected
F. inheriting it from his father
G. showing superior skills at war
H. being the wealthiest male among the tribe

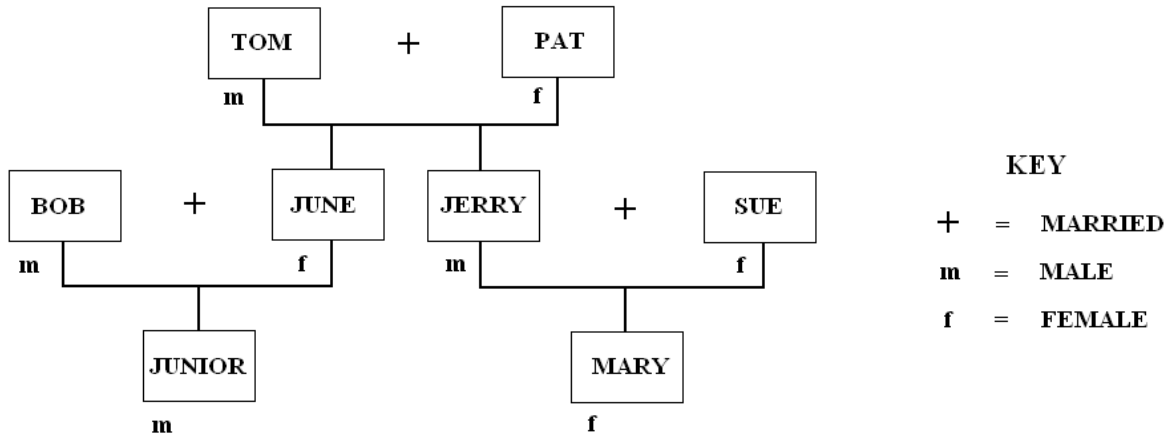

Use the information in the chart to answer items 14 - 17.

14	A chart such as the one above is known as a family A. tree B. history C. diagram D. generation
15	Tom is Junior's A. uncle B. father C. cousin D. grandfather
16	Junior is Mary's A. uncle B. nephew C. cousin D. brother
17	How many generations are represented on the chart? A. Two B. Three C. Four D. Eight

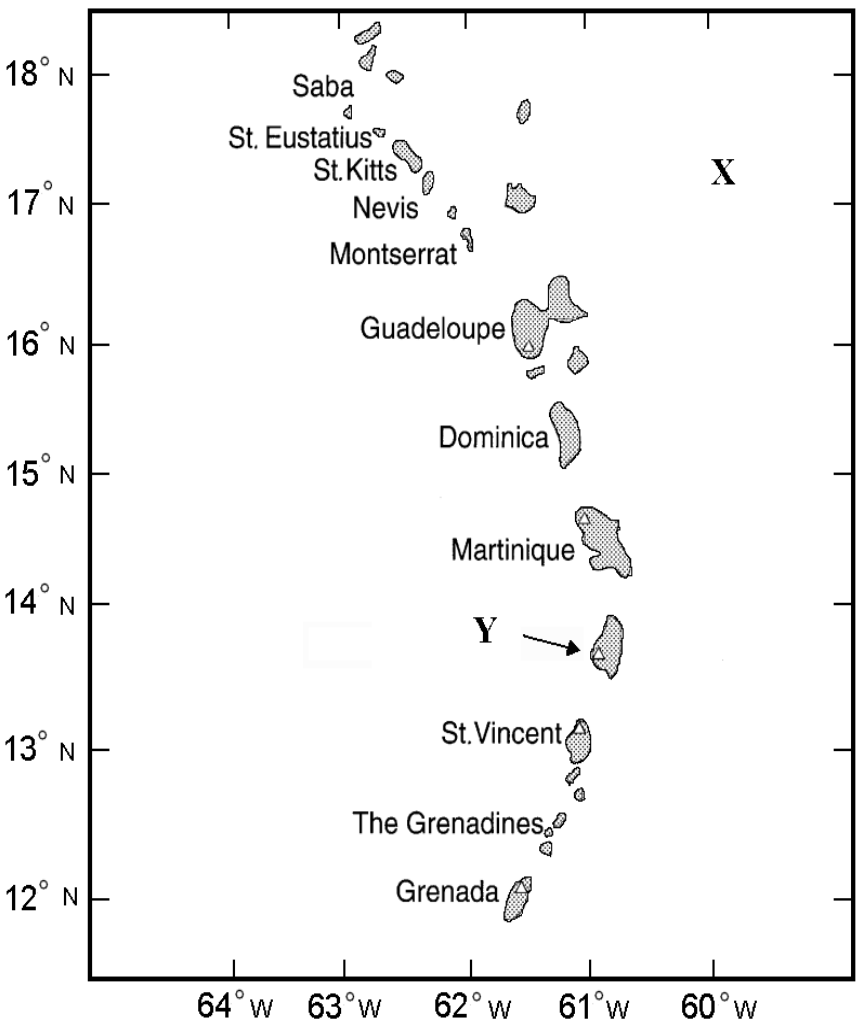

18	The Eastern Caribbean Central Bank is responsible for issuing currency to all of the following islands **EXCEPT** A. Antigua B. Barbados C. Grenada D. St. Kitts
19	**Use the Map to answer questions 19 to 22** This group of islands is called A. Lesser Antilles B. Greater Antilles C. Dutch Antilles D. Caribbean Antilles
20	The body of water labelled **X** is A. Red Sea B. Pacific Ocean C. Atlantic Ocean D. Caribbean Sea
21	The country labelled **Y** is A. St. Lucia B. Trinidad C. Jamaica D. Barbados
22	This country is located approximately 61.3° W and 16° N A. Dominica B. Guadeloupe C. Martinique D. Montserrat

23	The trumpet belongs to the group of instruments known as A. brass B. strings C. wood-winds D. percussion
24	All these are musical notes **EXCEPT** A. Cuatro B. Minim C. Crotchet D. Semibreve
25	In the Caribbean, Bob Marley is to Reggae as the Mighty Sparrow is to A. Gospel B. Calypso C. Hip Hop D. Dance Hall
26	Musical symbols are often written on five lines and four spaces called the A. staff B. quaver C. treble clef D. time signature
27	The person who directs a choir or an orchestra is the A. producer B. contractor C. instructor D. conductor
28	The winner of the Stanford 20/20 Cricket Competition in 2008 was A. Jamaica B. Guyana C. Trinidad and Tobago D. St. Vincent and the Grenadines

29	Saska Diamond, St. Vincent and the Grenadines sports personality for 2007, excelled in the field of A. Tennis B. Netball C. Athletics D. Basketball
30	All of the following cultural art forms originated in the Caribbean **EXCEPT** A. Blues B. Reggae C. Calypso D. Steel pan
31	HIV/AIDS is most likely to be spread by an HIV infected person through A. having unprotected sex B. sharing the same toilet seat C. drinking from the same glass D. being bitten by the same mosquito
32	Nutritional anaemia results when the body lacks A. calcium B. iodine C. iron D. vitamin c
33	Anna chooses to study for her exam instead of watching television. The life skill she demonstrates is A. Empathy B. Self-Awareness C. Decision Making D. Problem Solving

34	All of the following are good ways of resolving conflicts **EXCEPT** A. apologizing B. shaking hands C. speaking kindly D. calling the person 'names'
35	A person suffering from high-blood pressure needs to do all of the following **EXCEPT** A. eat fruits and vegetables B. exercise regularly C. eat salty foods D. avoid stress
36	Jason's mom packed a healthy snack for him to take to school. Which of the following did he eat? A. Banana, sweets, sandwich B. Orange, biscuit, chocolate C. Apple, banana, guava D. Corncurls, apple, orange
37	Eating foods rich in fibre or roughage will **most likely** prevent A. diarrhoea B. sore throat C. constipation D. anaemia
38	All of the following are bad health practices **EXCEPT** A. smoking B. drinking alcohol C. having unprotected sex D. participating in sports
39	Jason's dad hugs him often and listens to him when he speaks. Jason most likely should feel A. capable and loved B. afraid and shy C. unloved and dumb D. worthless and ineffective

40 Tooth decay will **most likely** occur if you

E. brush your teeth irregularly
F. drink water containing fluoride
G. eat fruits and vegetables
H. visit the dentist regularly

41 All of these emit light waves **EXCEPT:**

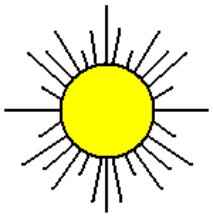
The Sun

A

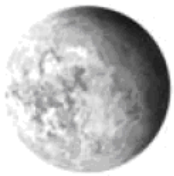
The Moon

B

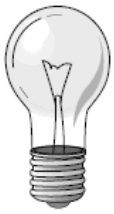
A Light Bulb

C

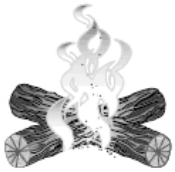
A Camp Fire

D

42

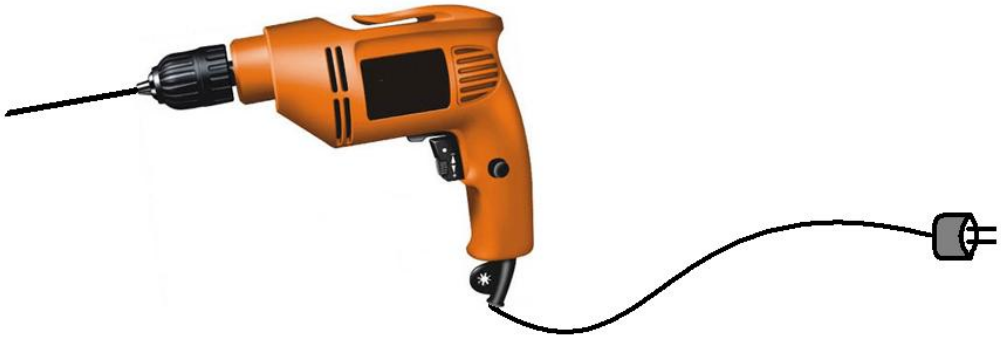

When in operation, this tool transforms electrical energy into this useful form of energy:

A sound energy B solar energy

C chemical energy D mechanical energy

43

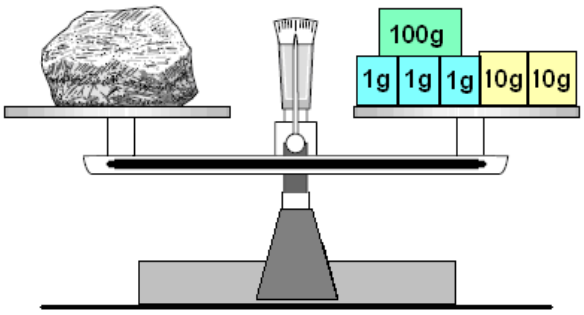

Which of these is the **MOST** accurate reading of the mass of the rock on the balance scale?

A 33 g

B 120.3 g

C 123 g

D 303 g

44 Which of the following is a benefit that many flowering plants get from animals?

A. Seeds carried to new places
B. Shelter from direct sunlight
C. Moisture to prevent wilting
D. Oxygen to use in photosynthesis

45

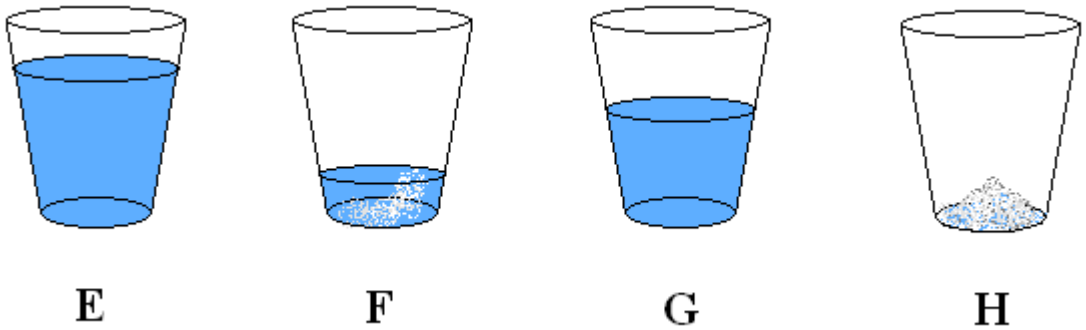

Which arrangement of the pictures above shows what happens to a glass of salt water when it is left out on a counter for several weeks?

A. H → F → E → G

B. H → G → F → E

C. E → G → F → H

D. E → F → G → H

46 If the Earth moved farther away from the sun, which of these would probably happen?

A. There would be colder weather.
B. There would be more seasons.
C. There would be no moon.
D. There would be more solar eclipses.

47

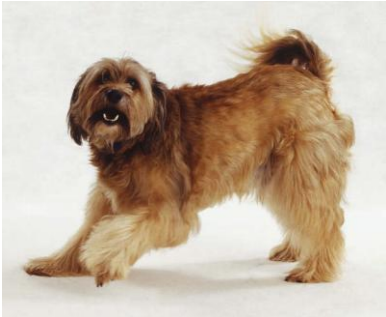

Based on the picture above, which of these is a conclusion rather than an observation?

A. This animal has hair
B. This animal is standing
C. This animal has four legs
D. This animal is a mammal

48 Which of the following measurements is **MOST LIKELY** the mass of a pencil?

A. 17 kilograms
B. 17 millimetres
C. 10 grams
D. 10 centimetres

49

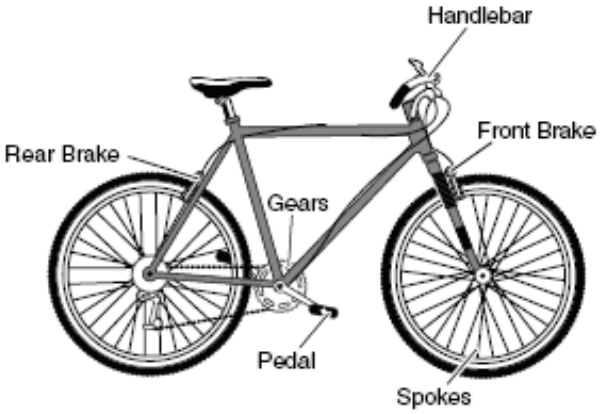

Use the picture of the bike to answer this question. Useful friction is created by the

A. spokes
B. brakes
C. curved handlebars
D. gears

50 A bird that dies benefits a tree by providing it with

A. water
B. oxygen
C. minerals
D. carbohydrates

51

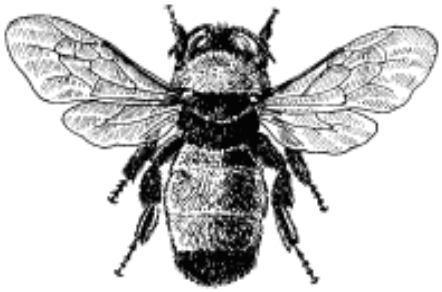

The picture shows a bumblebee. What about the bumblebee that is most helpful in identifying it as an insect?

A. Shape of eyes
B. Location of antennae
C. Number of legs
D. Presence of wings

52

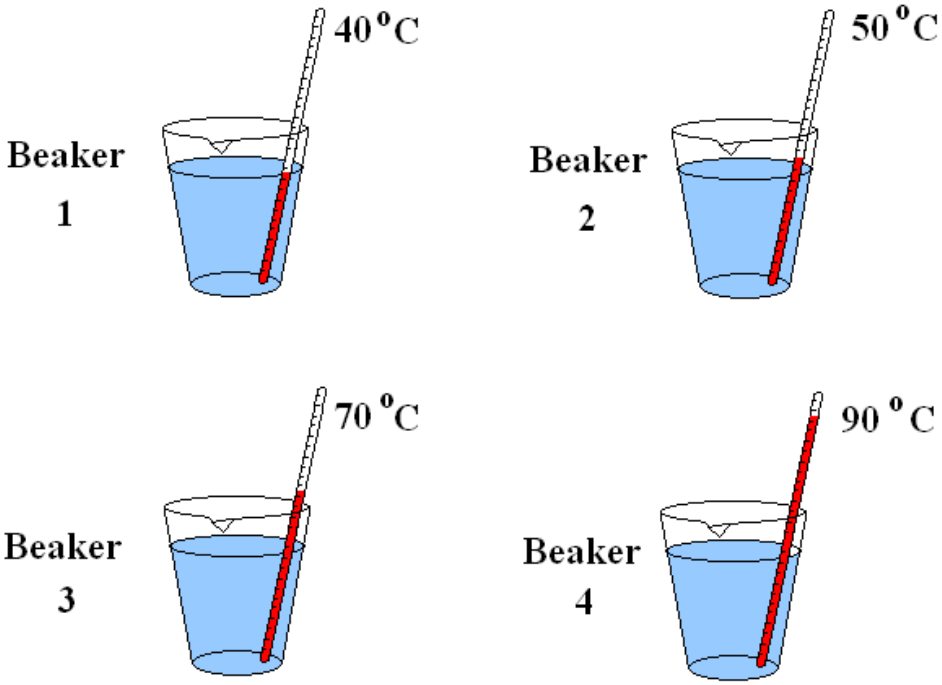

Use information provided by the diagram, to answer this question. In which beaker of water will sugar dissolve the **FASTEST?**

A. Beaker 1
B. Beaker 2
C. Beaker 3
D. Beaker 4

53

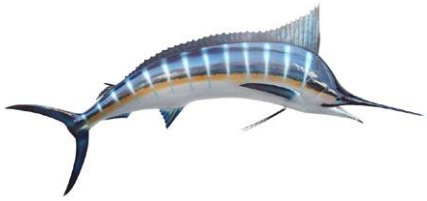

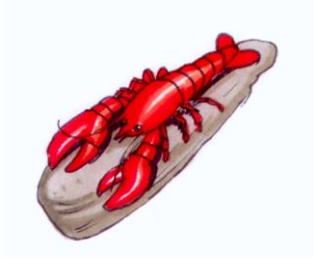

How is a Fish **DIFFERENT** from a Lobster ?

A. A fish is an animal.

B. A fish can reproduce.

C. A fish has a backbone.

D. A fish lives in water.

54 Many electrical wires are wrapped with a plastic coating because plastic is

A. a good insulator

B. more dense than copper

C. able to keep its shape

D. less expensive than steel

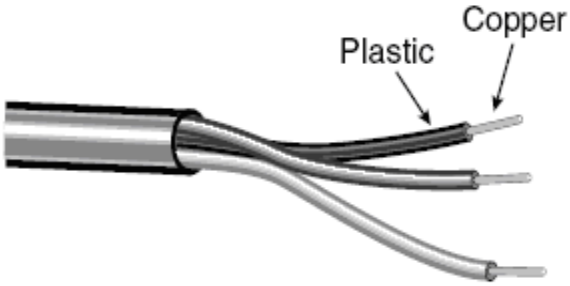

55 Which action can be used to prevent soil erosion?

A. Cutting down trees

B. Planting grass

C. Spraying soil with water

D. Raising grazing animals

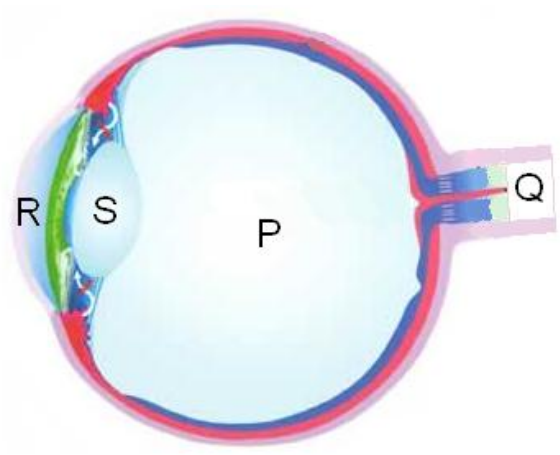

Use the diagram of the eye to answer questions 56 and 57

56 The part labelled **S** shows the

A. Retina
B. Lens
C. Iris
D. Pupil

57 Messages are sent to the brain by this part

A. P
B. Q
C. R
D. S

58 Which option in the table best describes what happens to bulbs X and Y in the circuit shown below?

	Bulb X	**Bulb Y**
A	ON	ON
B	ON	OFF
C	OFF	ON
D	OFF	OFF

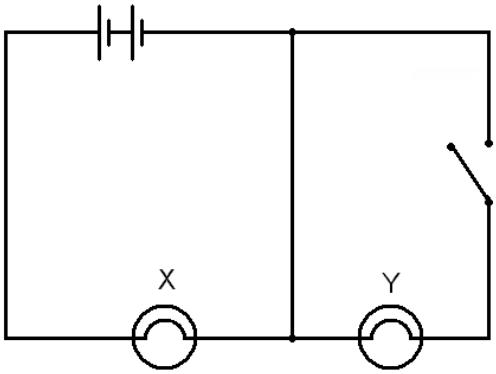

Use the food chain to answer questions 59 and 60.

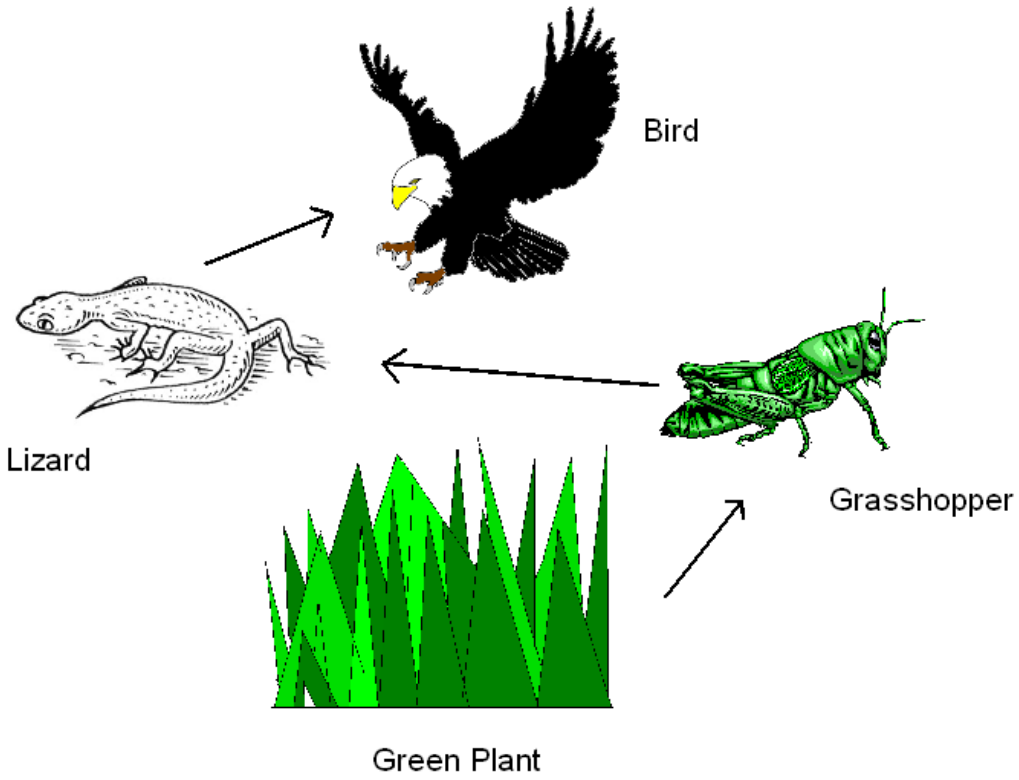

59 Which of the following is a producer?

A. Bird
B. Lizard
C. Grasshopper
D. Green Plant

60 The food chain shown by the diagram above is

A. Green Plant → Grasshopper → Lizard → Bird

B. Lizard → Bird → Grasshopper → Green Plant

C. Grasshopper → Lizard → Green Plant → Bird

D. Bird → Lizard → Grasshopper → Green Plant